Name: _____ Class: _____

Color the pairs making 10:

Identify and color the pairs of numbers that add up to **10**.

	5 and 3
	9 and 1
	5 and 5
	6 and 3
	8 and 2
	6 and 4