Name: _____ Class: _____

Count the sides and corners:

Count the number of sides and corners for each shape.
Write the numbers in the table.

Shape	Side	Corner
Circle 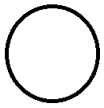		
Square 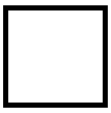		
Triangle 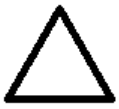		
Rectangle 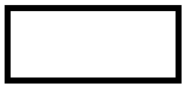		
Pentagon 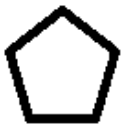		