Name: _____ Class: _____

# Cross out and Subtract:

Cross out the numbers (objects) to be subtracted and solve the subtraction.

| | |
|---|---|
| 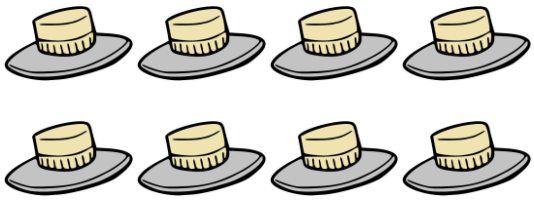 | 8 - 2 = ____ |
| 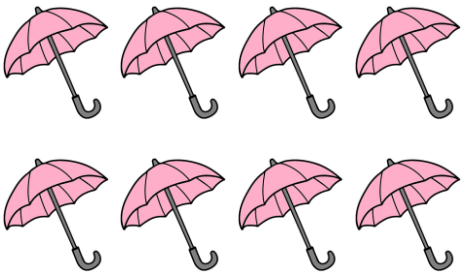 | 8 - 4 = ____ |
| 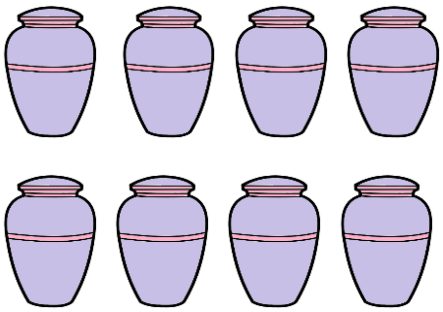 | 8 - 3 = ____ |
| 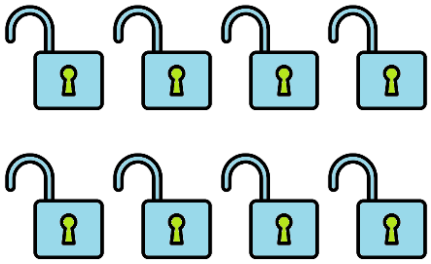 | 8 - 5 = ____ |