Name: _____ Class: _____

Greater than, less than, equal to:

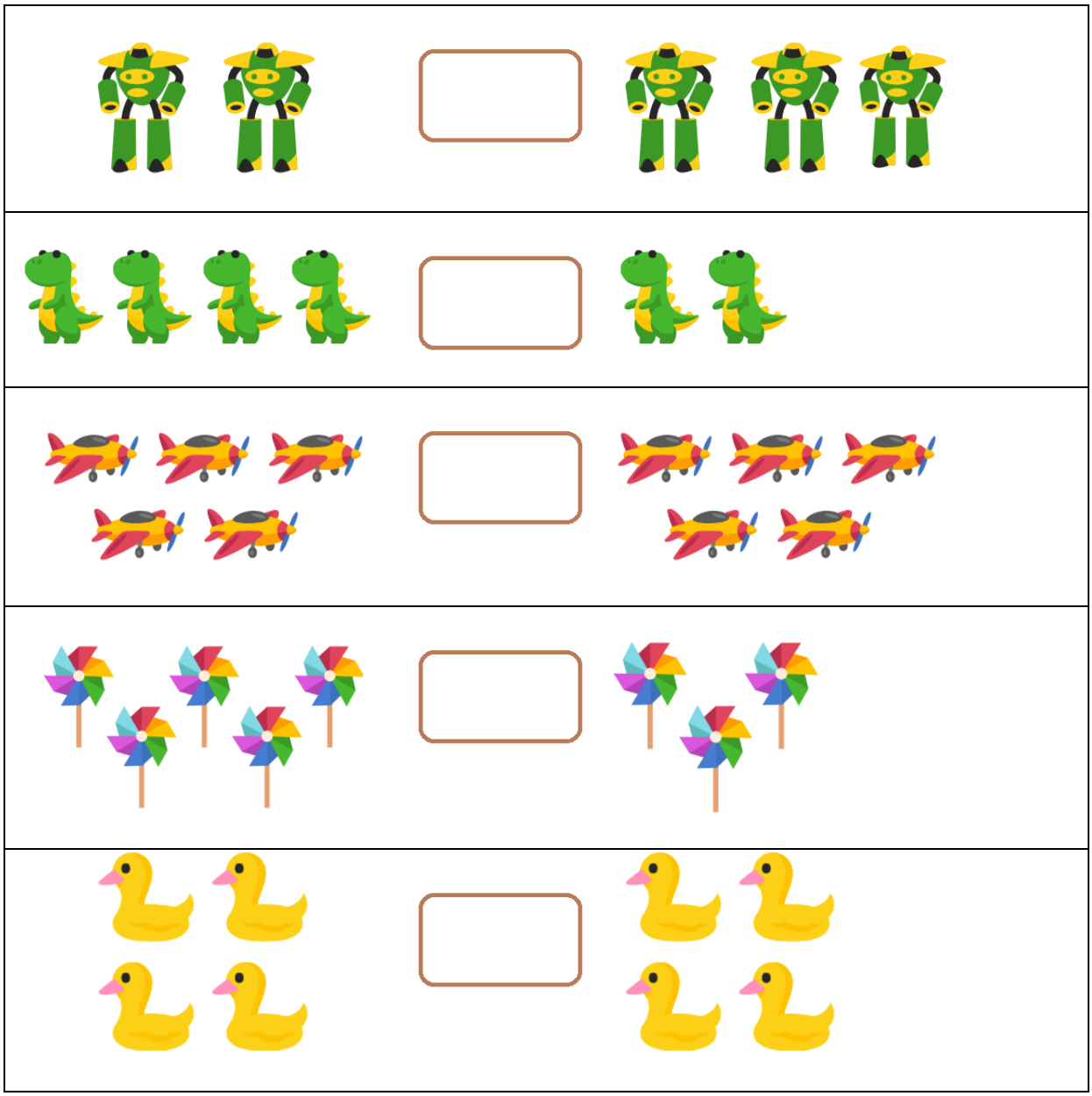

Count each group of items and write the correct sign < > or = in the empty boxes.