Name: _____ Class: _____

Subtract and draw:

Draw the missing items.

Draw the missing raindrops

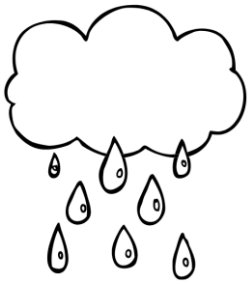

- 2 raindrops =

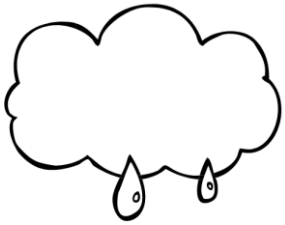

Draw the missing eggs

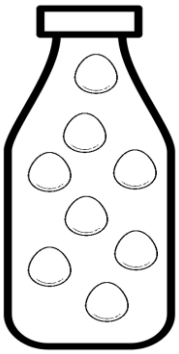

- 5 eggs =

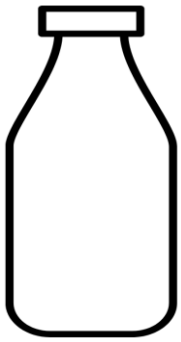

Draw the missing hearts

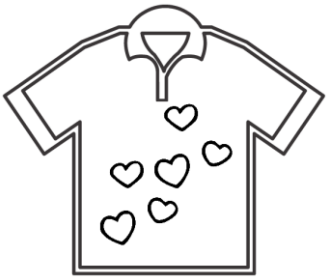

- 3 hearts =

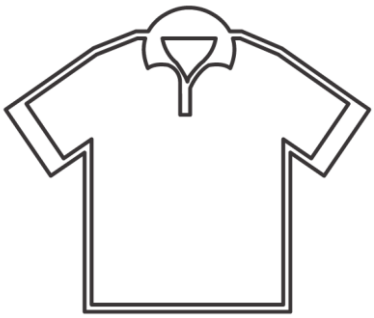