Name: _____ Class: _____

States of matter:

Look at the picture and circle the word which determines whether it is solid, liquid or gas.

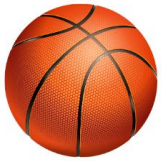 **Solid Liquid Gas**	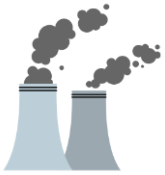 **Solid Liquid Gas**	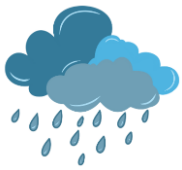 **Solid Liquid Gas**
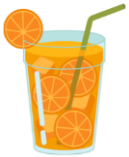 **Solid Liquid Gas**	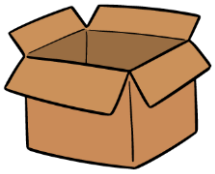 **Solid Liquid Gas**	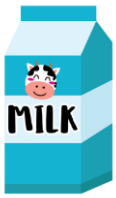 **Solid Liquid Gas**
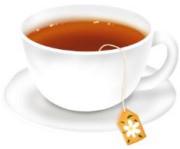 **Solid Liquid Gas**	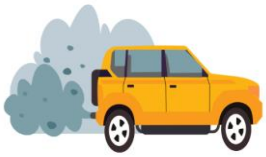 **Solid Liquid Gas**	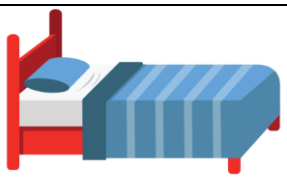 **Solid Liquid Gas**
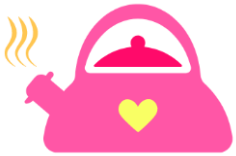 **Solid Liquid Gas**	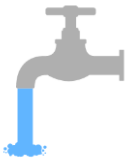 **Solid Liquid Gas**	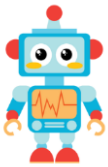 **Solid Liquid Gas**